Ficha

Geoplano; tangram

Desenha.

2 triângulos

4 quadrados

3 rectângulos

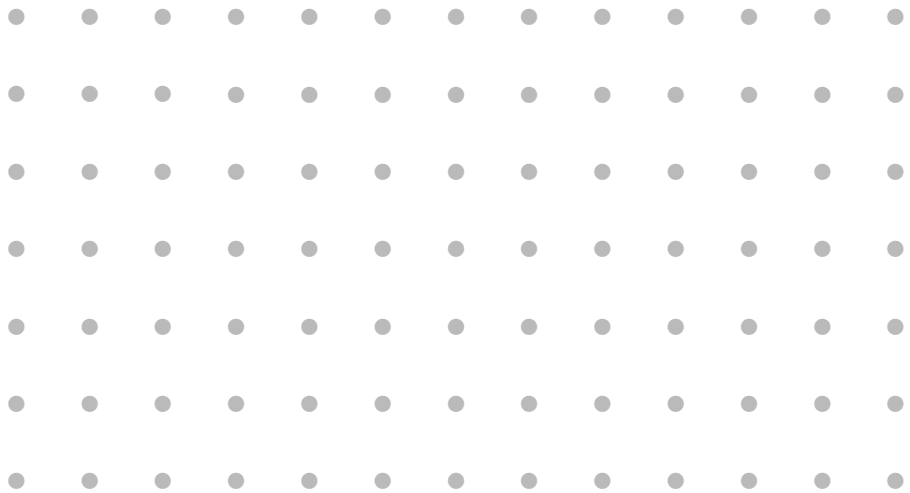

Conta.

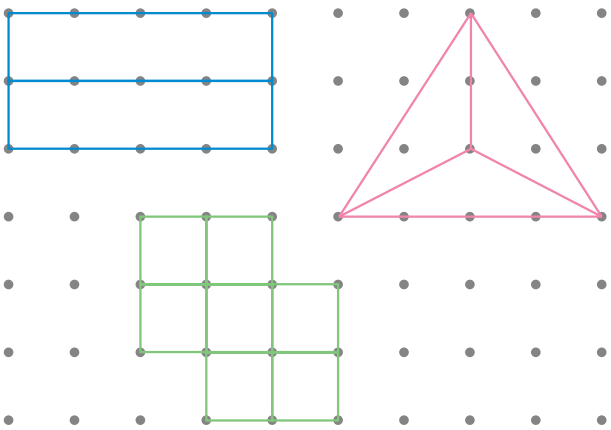

Quantos triângulos ?____

Quantos rectângulos ?____

Quantos quadrados ?____

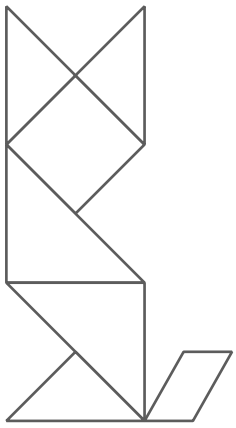

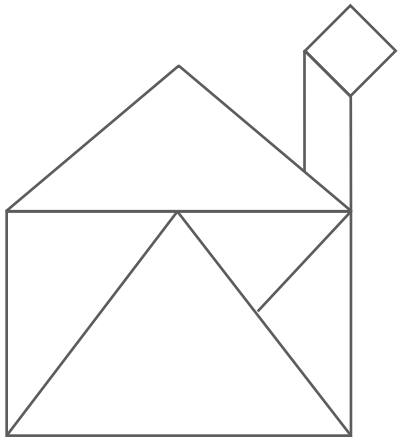

Usa o tangram e constrói figuras iguais. Pinta as figuras seguintes

Nome _____ ____/____/____