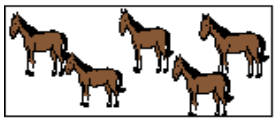

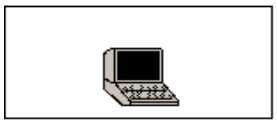

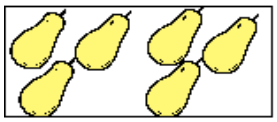

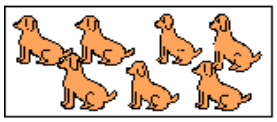

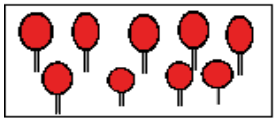

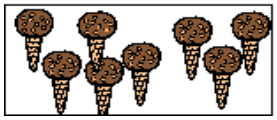

COLOQUE O NÚMERO CORRETO:

9

5

8

1

7

6

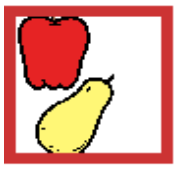

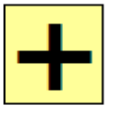

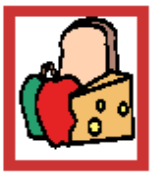

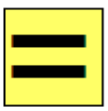

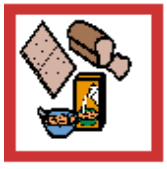

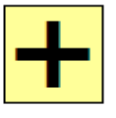

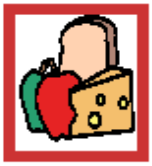

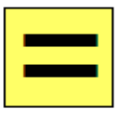

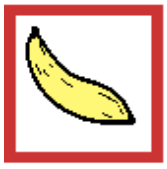

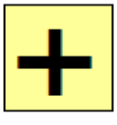

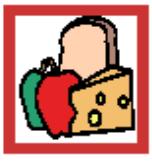

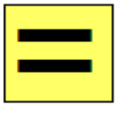

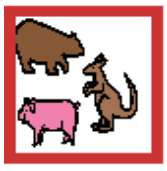

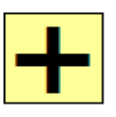

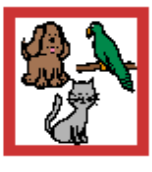

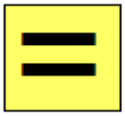

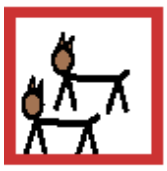

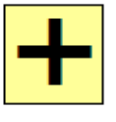

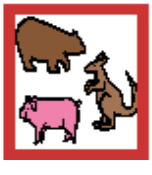

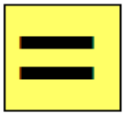

FAÇA OS CÁLCULOS.

5

6

7

8

9

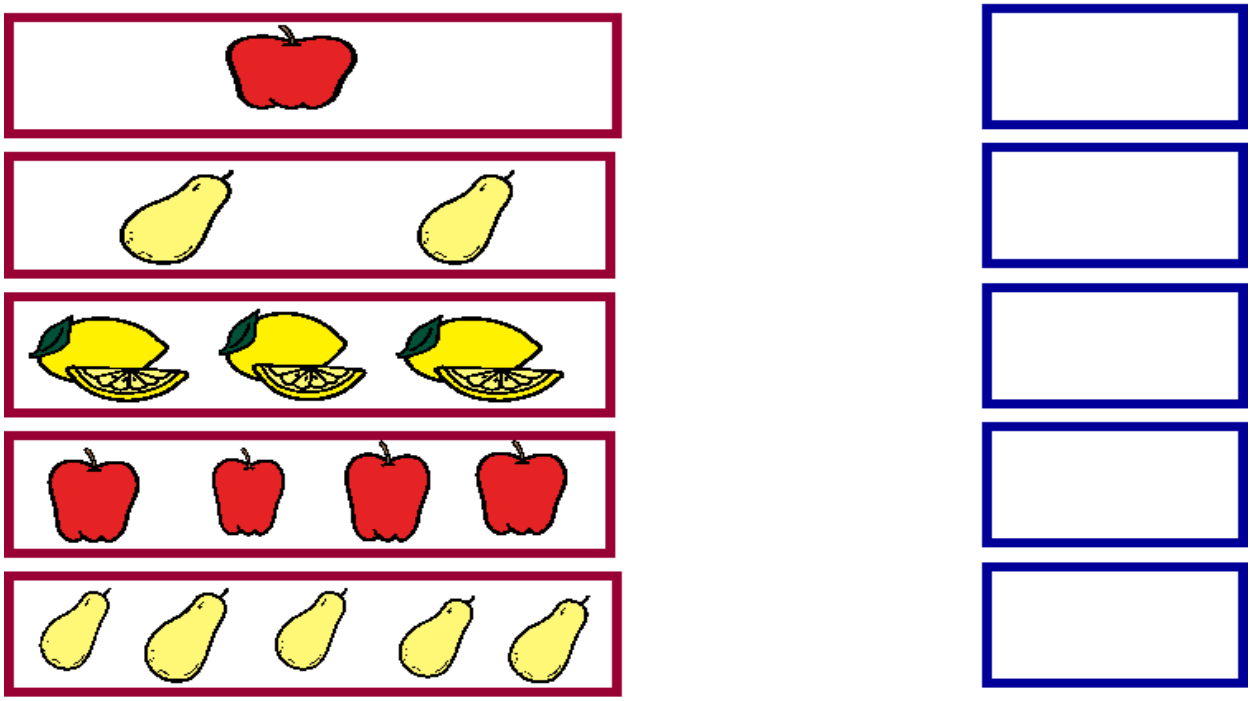

COLOQUE O NÚMERO:

5 3 1 2 4

COMPLETE COM OS NÚMEROS QUE FALTAM.

	1	2	3	4	5	6	7	8	9	10
		2			5		7		9	10
				4		6		8		
	1		3		5	6		8		10
		2		4			7		9	

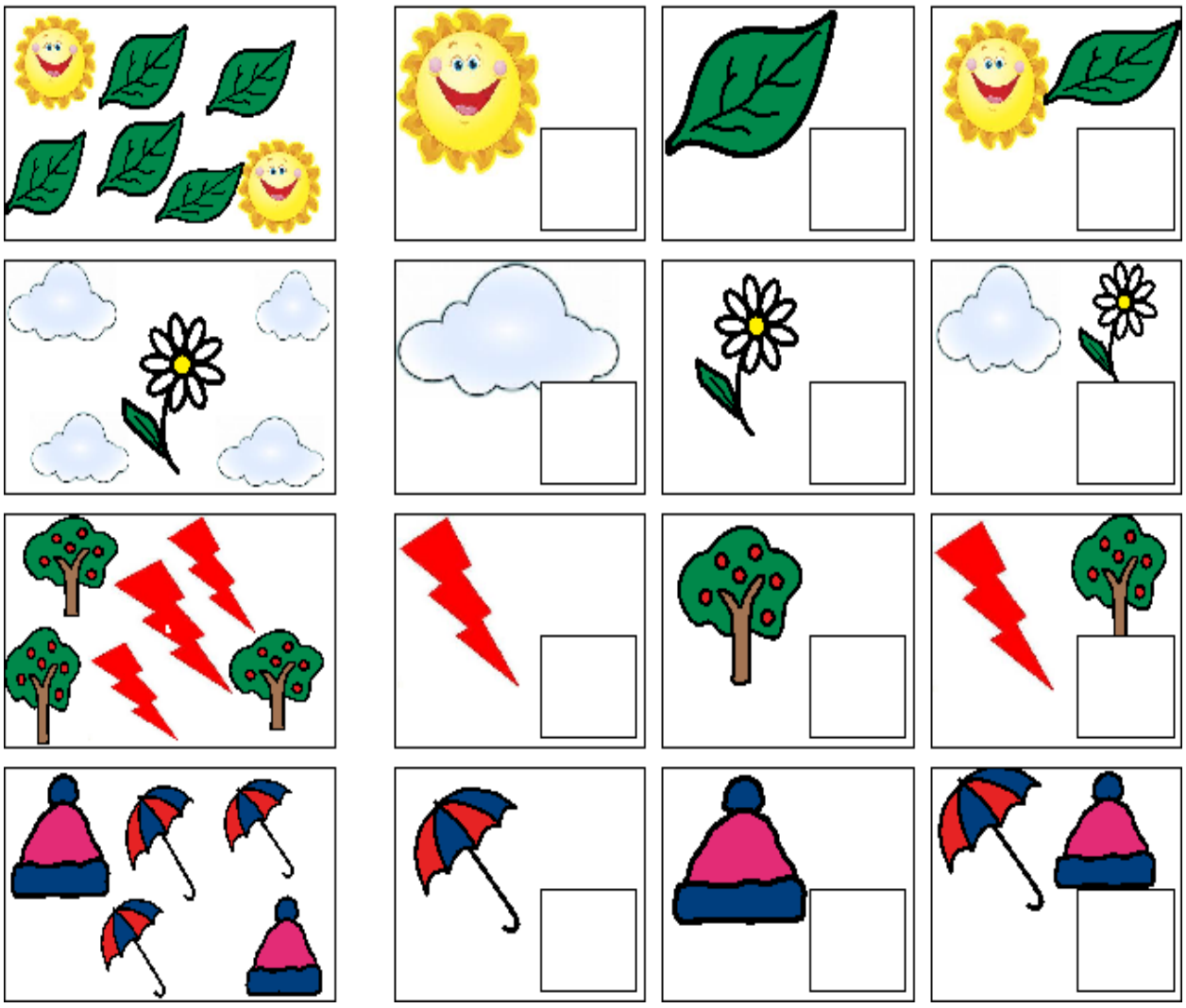

COLOQUE O NÚMERO DE DESENHOS QUE APARECE.

QUANTOS DEDOS TEM?

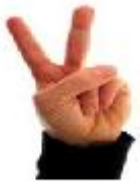	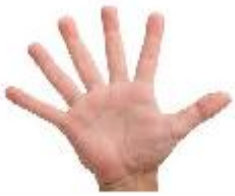	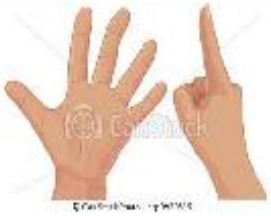	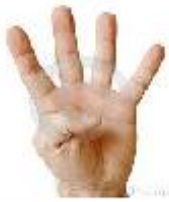
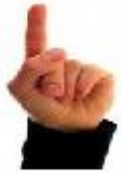	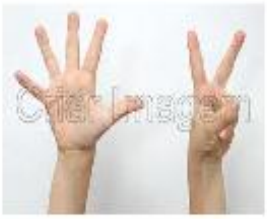	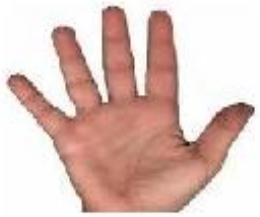	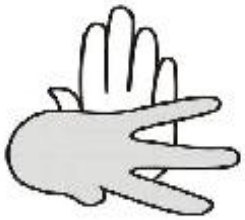
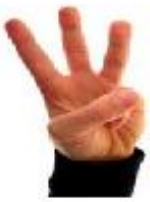	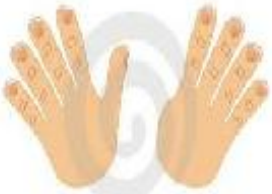	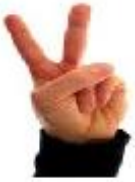	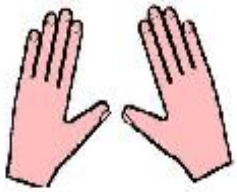

QUANTAS FRUTAS TEM?

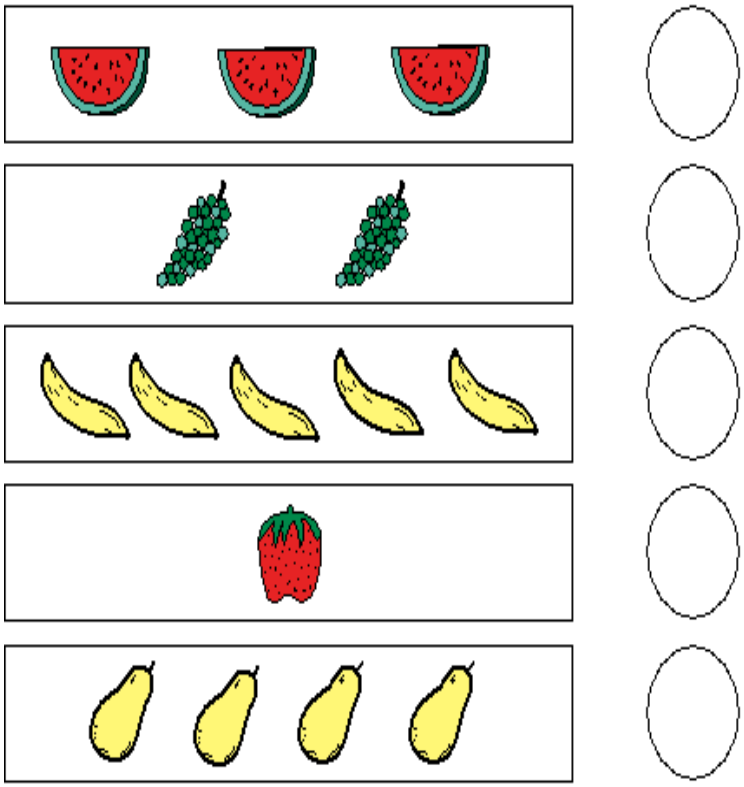

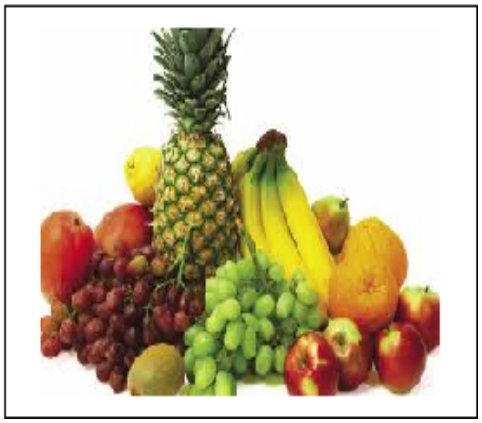

1 2 3 4 5

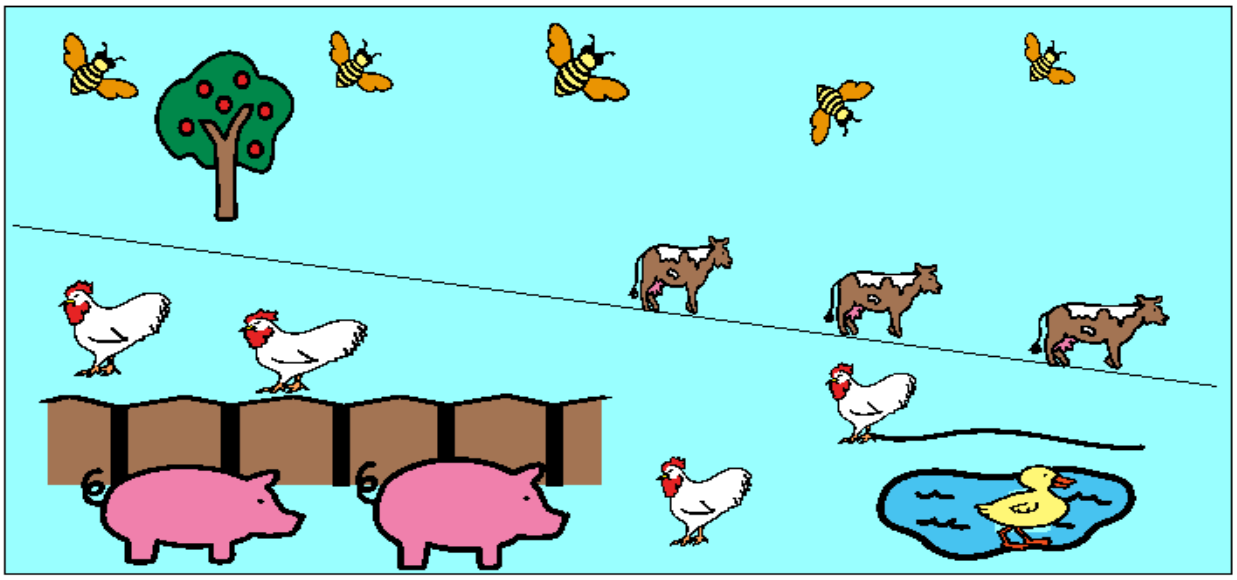

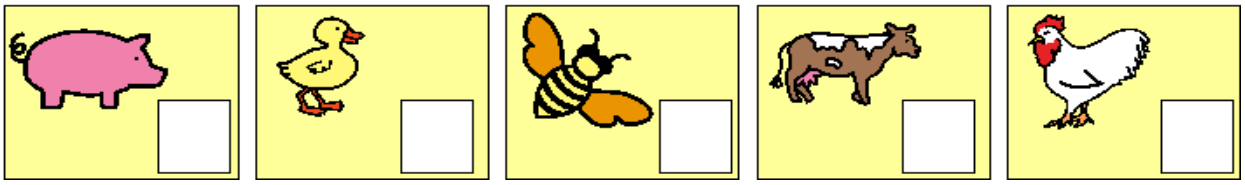

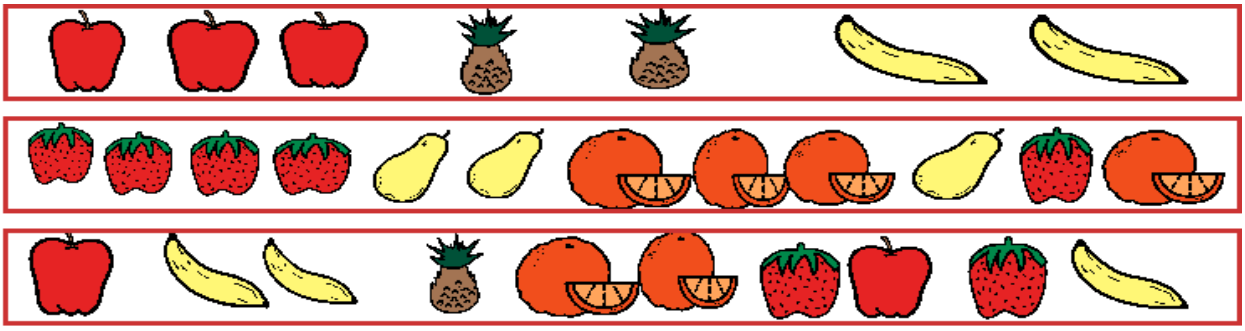

QUANTAS VEZES OS BICHINHOS APARECEM NA CENA?

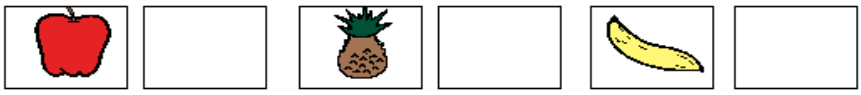

NA PRIMEIRA PRATELEIRA TEM:

NA SEGUNDA PRATELEIRA TEM:

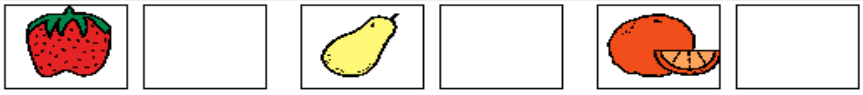

NA TERCEIRA PRATELEIRA TEM:

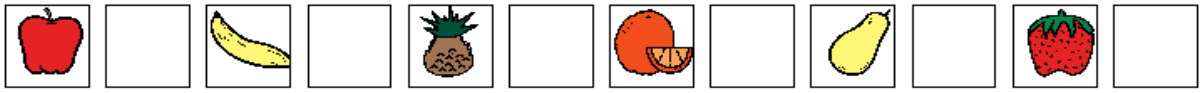

EM TODAS AS PRATELEIRAS TEM:

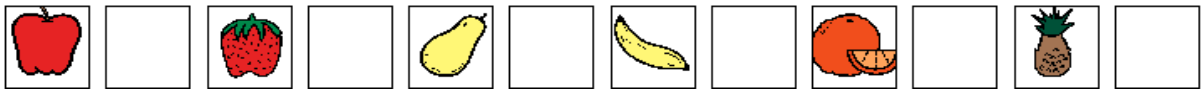

NUMERE OS PINTINHOS EM ORDEM CRESCENTE:

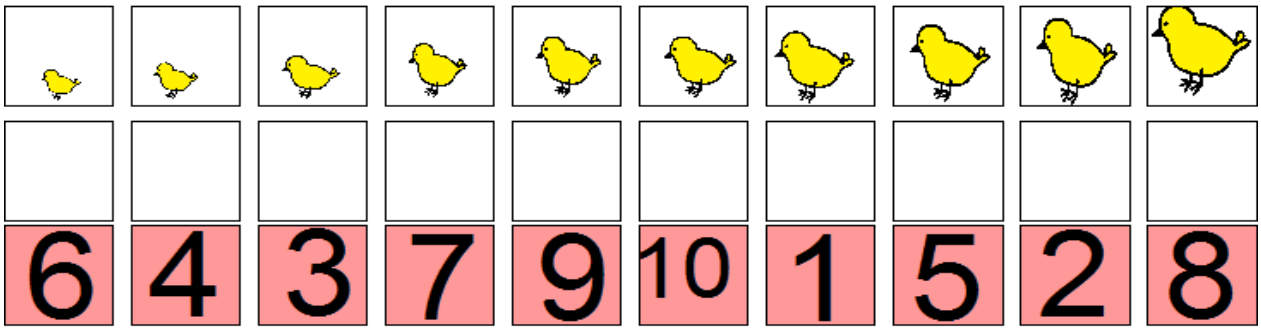

6	4	3	7	9	10	1	5	2	8

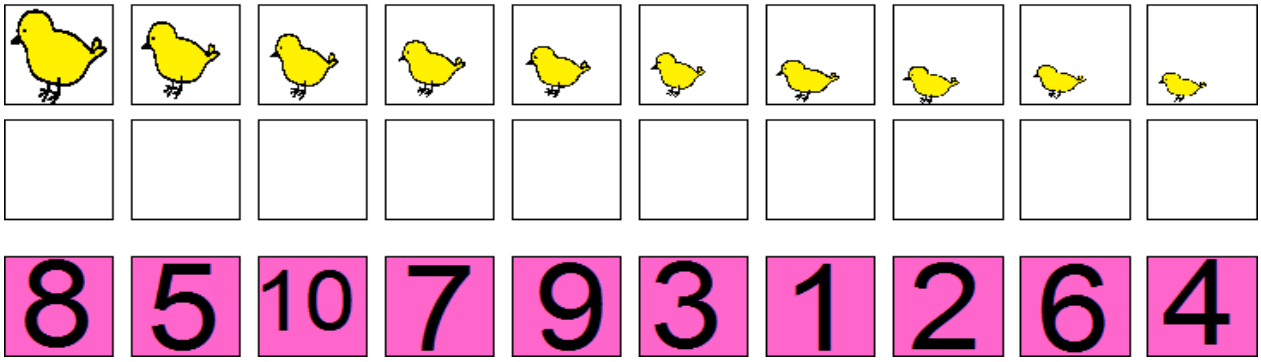

NUMERE OS PINTINHOS EM ORDEM DECRESCENTE:

8	5	10	7	9	3	1	2	6	4

$$\begin{array}{r} 1 \\ +\ 1 \\ \hline \square \end{array} \qquad \begin{array}{r} 2 \\ +\ 1 \\ \hline \square \end{array} \qquad \begin{array}{r} 3 \\ +\ 1 \\ \hline \square \end{array}$$

$$\begin{array}{r} 5 \\ +\ 1 \\ \hline \square \end{array} \qquad \begin{array}{r} 6 \\ +\ 1 \\ \hline \square \end{array} \qquad \begin{array}{r} 7 \\ +\ 1 \\ \hline \square \end{array}$$