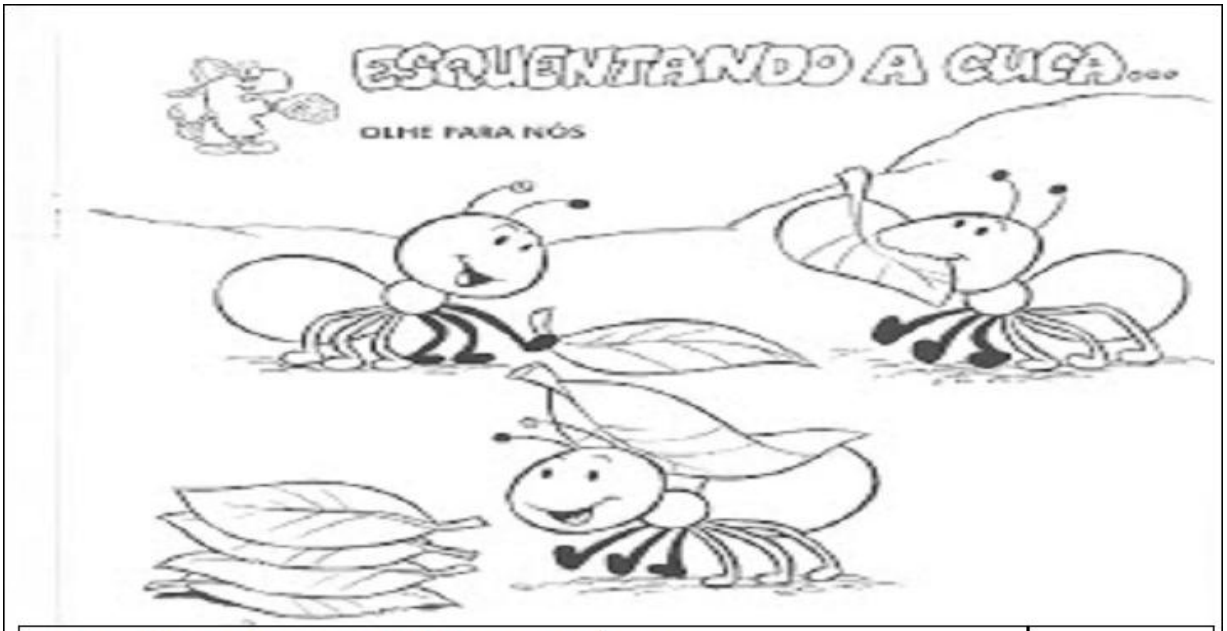

QUANTAS SOMOS NÓS?	
QUANTAS PATAS TEMOS CADA UMA?	
AO TODO, QUANTAS PATAS TEMOS?	

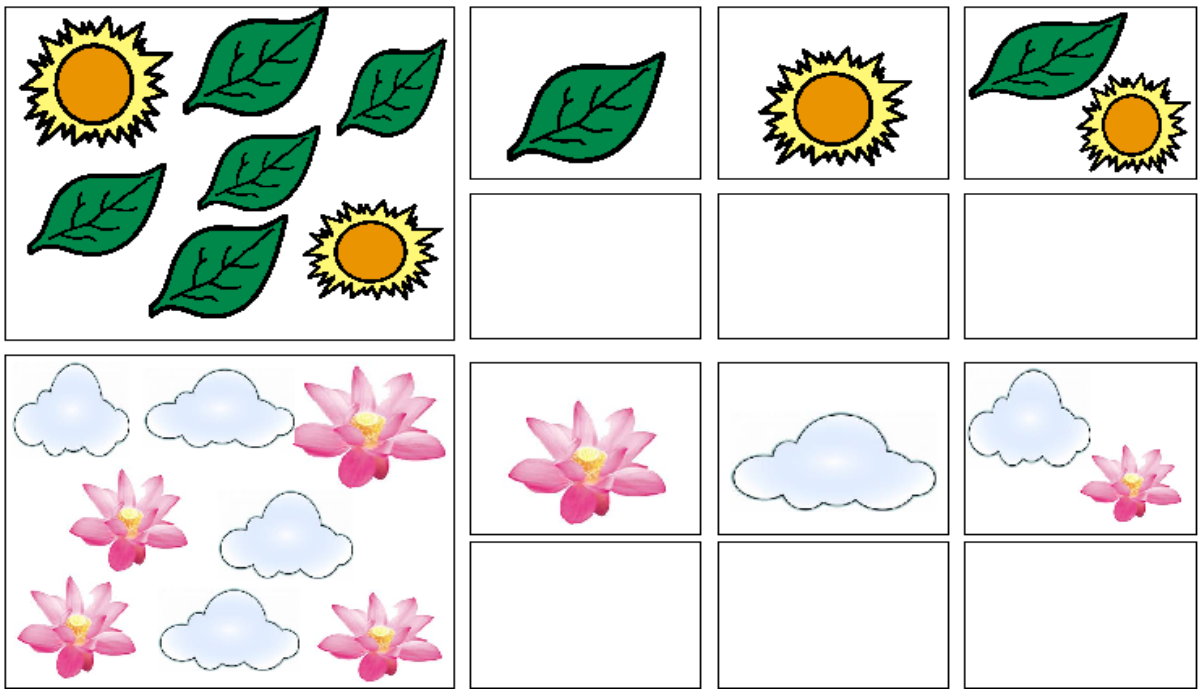

OBSERVE OS CONJUNTOS E COMPLETE O QUADRO:

OBSERVE OS CONJUNTOS E COMPLETE O QUADRO:

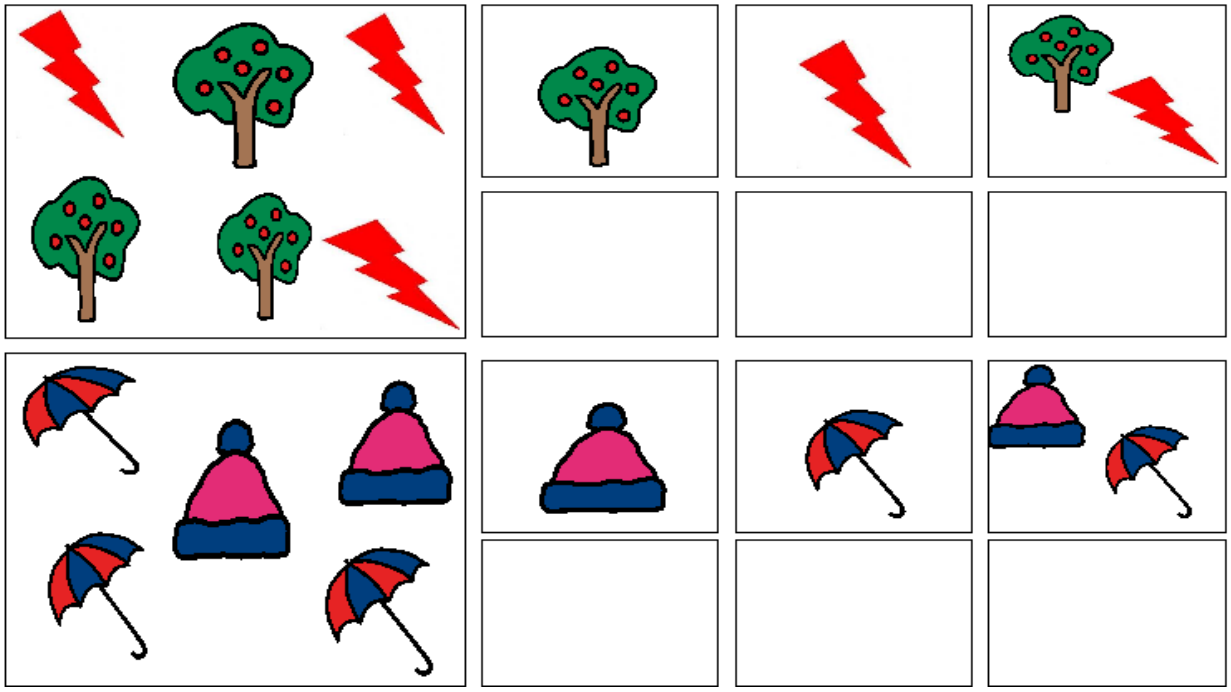

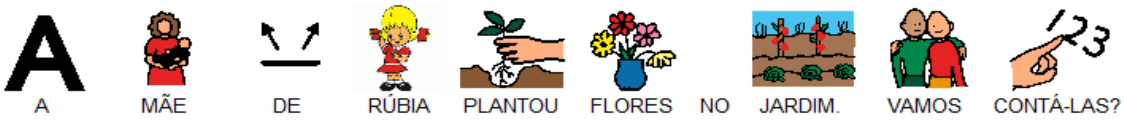

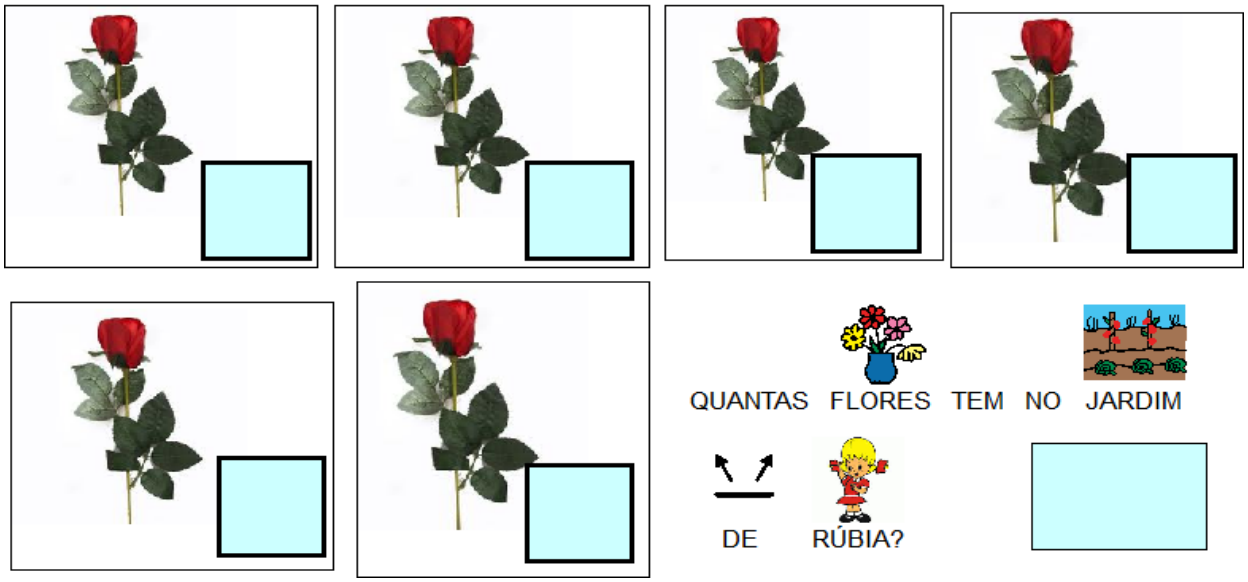

QUE PENA! NEM TODAS AS FLORES ABRIRAM? MARQUE AS ABERTAS?

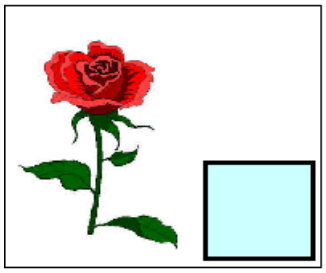
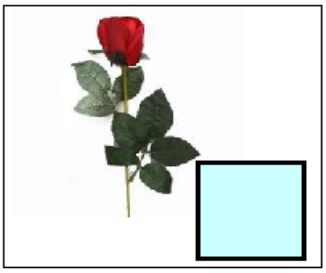
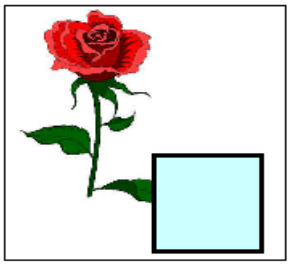
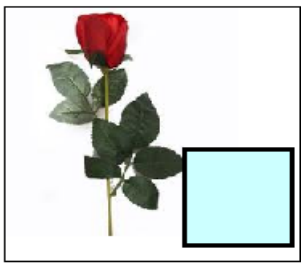
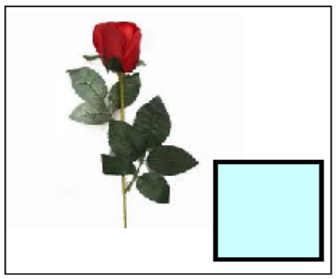
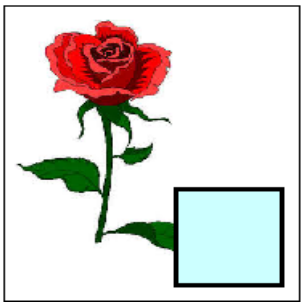

QUANTAS FLORES ABRIRAM NO

JARDIM DE RÚBIA?

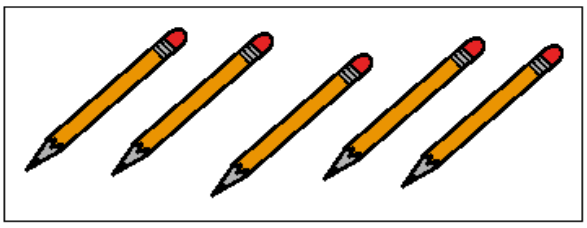

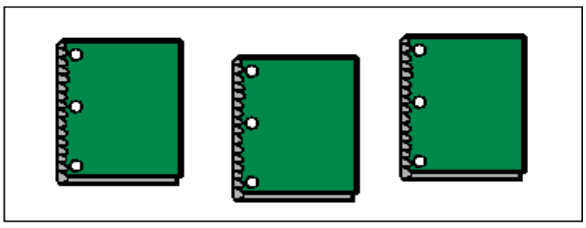

RENATO GOSTA MUITO DE ESTUDAR. ELE LEVA NA MOCHILA:

QUANTOS ?

QUANTOS ?

QUANTOS E ?

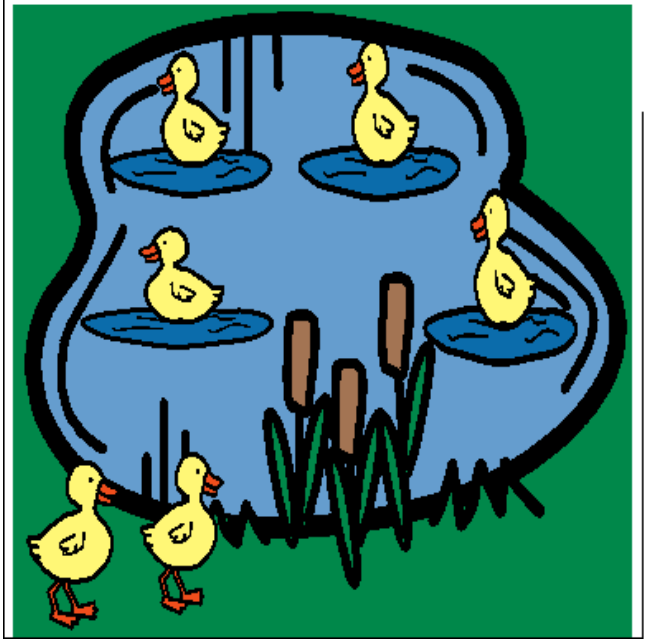

NUM LAGO PERTO DA CASA DE MARCELA NADAVAM ALGUNS PATINHOS.

QUANTOS PATINHOS ESTÃO NO LAGO?

QUANTOS PATINHOS ESTÃO FORA DO LAGO?

QUANTOS PATINHOS AO TODO?

MANUEL TEM:

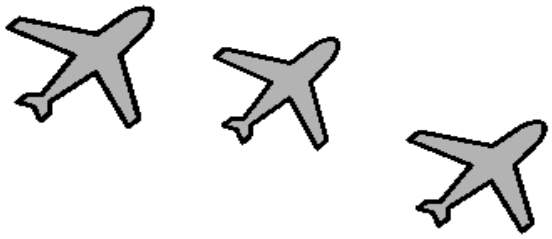

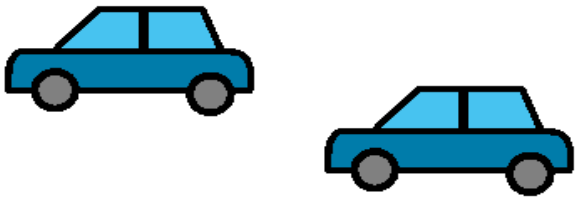

QUANTOS ?

QUANTOS ?

QUANTOS E ?

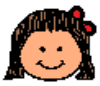
LÚCIA FOI A 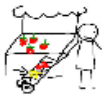
FEIRA & 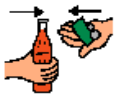

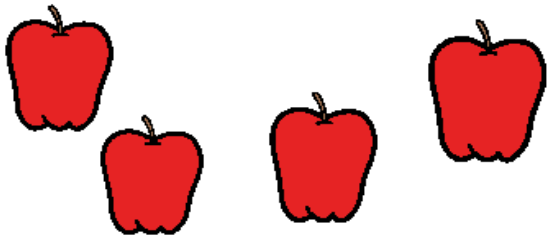

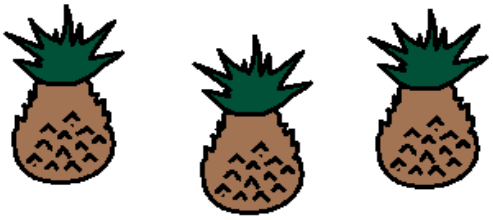

E COMPROU:

QUANTAS 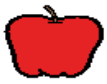 ?

QUANTOS 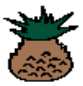 ?

QUANTAS 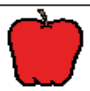 E 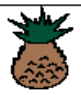 ?

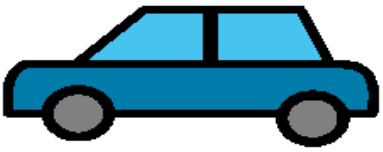

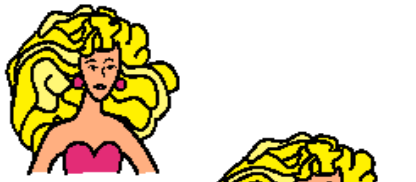

COLOQUE O NÚMERO (0) NOS CONJUNTOS VAZIOS:

CONTE CADA PRODUTO DA PRATELEIRA E COLOQUE O NÚMERO CORRETO:

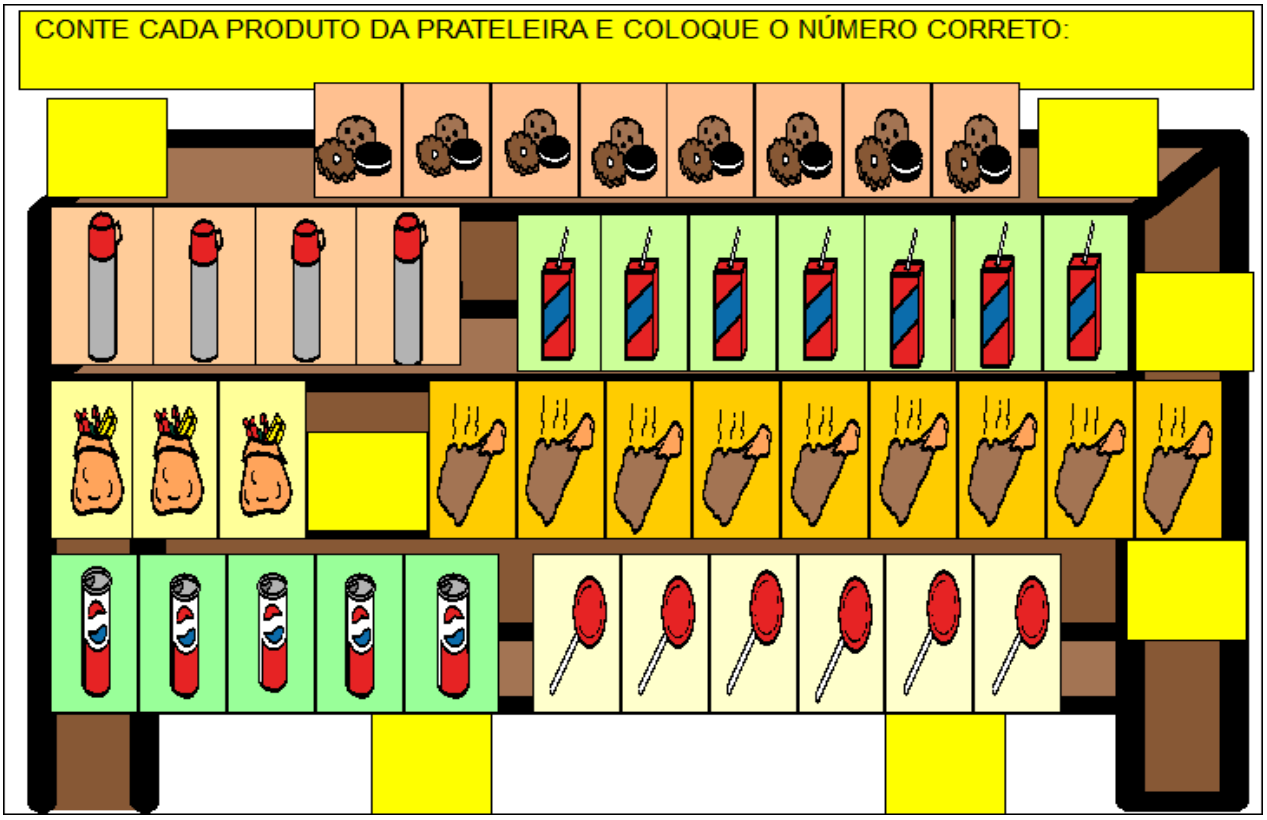

COLOQUE O NÚMERO AO LADO DO NOME DELE:

2		UM
5		DOIS
4		TRÊS
1		QUATRO
3		CINCO